UNIVERSITY OF CAMBRIDGE INTERNATIONAL EXAMINATIONS
General Certificate of Education Ordinary Level

**COMBINED SCIENCE** **5129/12**

Paper 1 Multiple Choice **October/November 2013**

**1 hour**

Additional Materials: Multiple Choice Answer Sheet
Soft clean eraser
Soft pencil (type B or HB is recommended)

**READ THESE INSTRUCTIONS FIRST**

Write in soft pencil.
Do not use staples, paper clips, highlighters, glue or correction fluid.
Write your name, Centre number and candidate number on the Answer Sheet in the spaces provided unless this has been done for you.
DO **NOT** WRITE IN ANY BARCODES.

There are **forty** questions on this paper. Answer **all** questions. For each question there are four possible answers **A**, **B**, **C** and **D**.
Choose the **one** you consider correct and record your choice in **soft pencil** on the separate Answer Sheet.

**Read the instructions on the Answer Sheet very carefully.**

Each correct answer will score one mark. A mark will not be deducted for a wrong answer.
Any rough working should be done in this booklet.
A copy of the Periodic Table is printed on page 20.
Electronic calculators may be used.

This document consists of **18** printed pages and **2** blank pages.


© UCLES 2013


https://xtremepape.rs/

**1**

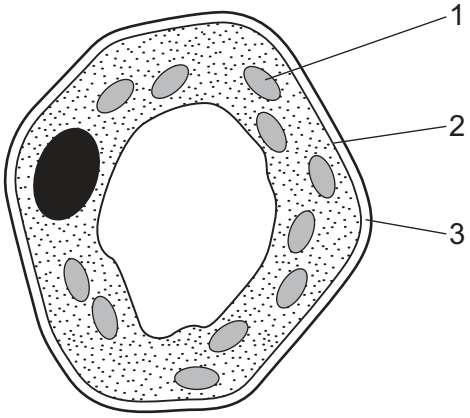

The diagram shows a plant cell as seen under a microscope.

Which of the numbered parts carry out these functions?

| | controlling entry of dissolved substances | formation of carbohydrates |
|---|---|---|
| **A** | 1 | 3 |
| **B** | 2 | 1 |
| **C** | 3 | 2 |
| **D** | 3 | 1 |

**2**

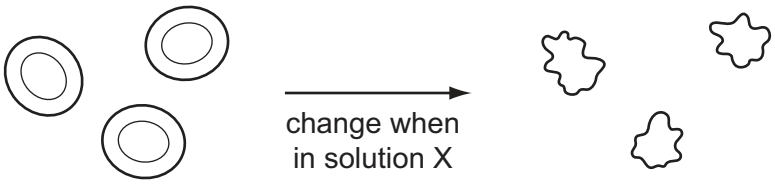

The diagram represents how some red blood cells change when they are placed in solution X.

What describes the water concentration in solution X and in which direction does water move?

| | water concentration in solution X | direction of water movement |
|---|---|---|
| **A** | higher than in cells | into the cells |
| **B** | higher than in cells | out of the cells |
| **C** | lower than in cells | into the cells |
| **D** | lower than in cells | out of the cells |



https://xtremepape.rs/

**3**

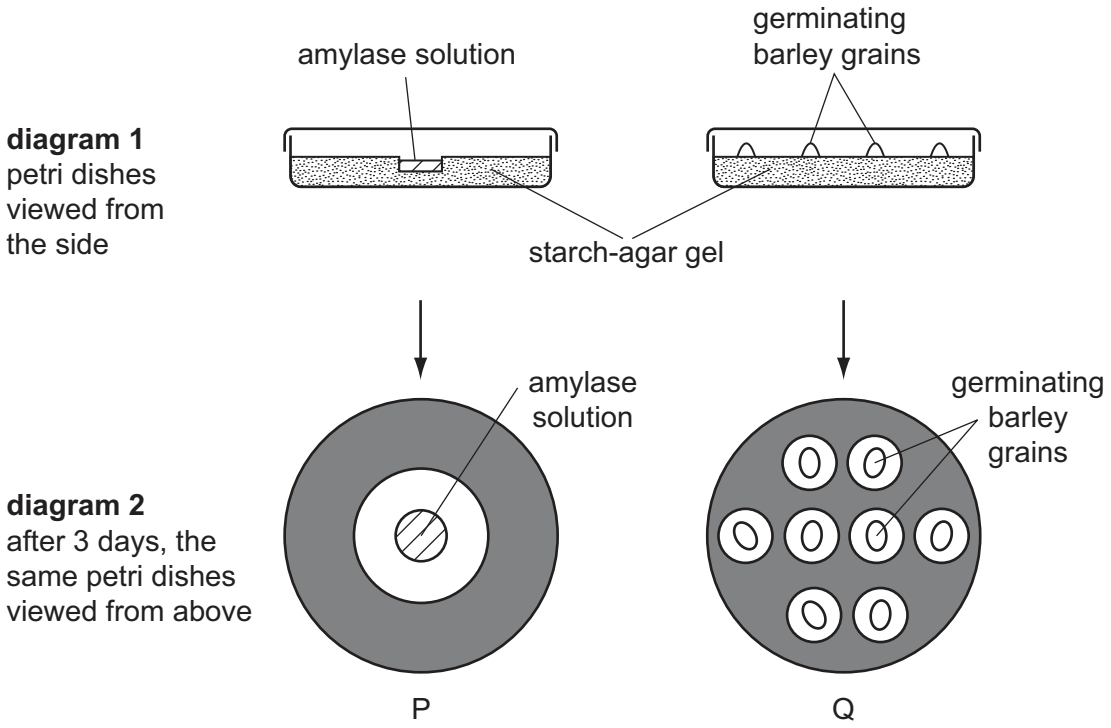

**diagram 1**

In an experiment to investigate germinating barley grains, two petri dishes are set up as shown in diagram 1 and left for three days.

Iodine solution is then added to the starch-agar gel. The results are shown in diagram 2. The shaded areas indicate the presence of starch.

petri dishes viewed from the side

**diagram 2**
after 3 days, the same petri dishes viewed from above

What is shown by dishes P and Q?

| | dish P | dish Q |
|---|---|---|
| **A** | amylase digests starch | germinating barley grains digest starch |
| **B** | amylase digests starch | germinating barley grains do not digest starch |
| **C** | barley grains produce amylase | germinating barley grains digest starch |
| **D** | barley grains produce amylase | germinating barley grains do not digest starch |

**4** What is caused by the lack of nitrate ions in plant leaves?

**A** all leaves very dark green

**B** leaves yellow between the veins

**C** pale leaves with poor growth

**D** wilting of the leaves



https://xtremepape.rs/

**5**

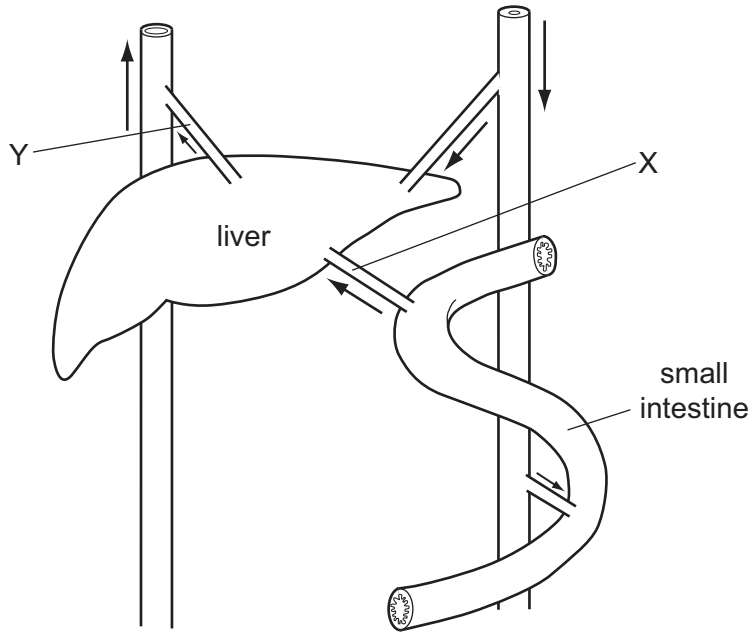

The diagram represents the liver and associated blood vessels.

After a meal, how do the levels of glucose and urea in the blood change as the blood passes from X to Y?

| | glucose | urea |
|---|---|---|
| **A** | decrease | decrease |
| **B** | decrease | increase |
| **C** | increase | decrease |
| **D** | increase | increase |



https://xtremepape.rs/

**6**

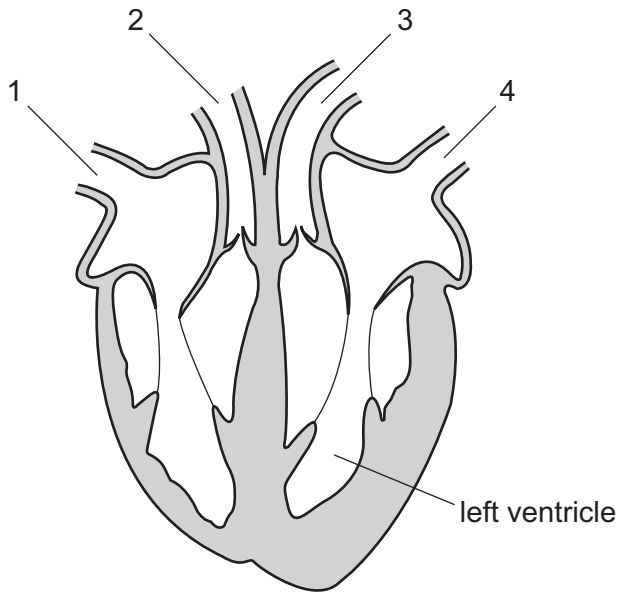

The diagram shows a vertical section through the heart.

Which numbered blood vessels carry out these functions?

| | carries blood to lungs | carries blood from body |
|---|---|---|
| **A** | 1 | 4 |
| **B** | 2 | 1 |
| **C** | 3 | 2 |
| **D** | 4 | 3 |

**7** What is the approximate oxygen content of expired air?

**A** 0 % **B** 16 % **C** 20 % **D** 79 %

**8**

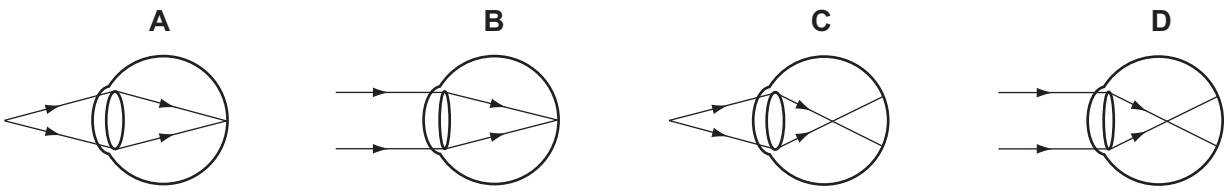

Which diagram shows how light from a near object is focused on the retina to form a clear image?

https://xtremepape.rs/

**9** What are the effects of alcohol and heroin on the body?

| | alcohol | heroin |
|---|---|---|
| **A** | depressant | depressant |
| **B** | depressant | stimulant |
| **C** | stimulant | depressant |
| **D** | stimulant | stimulant |

**10** Which statement is **not** correct?

**A** A producer can have more than one consumer.

**B** Energy flowing through biological systems is recycled.

**C** Food chains show energy flow in ecosystems.

**D** The Sun is the principal source of energy input into biological systems.

**11** Which human activity has caused most damage to tropical rain forests?

**A** burning fossil fuels

**B** flooding of land

**C** logging for timber

**D** searching for medicinal plants

**12** After sexual intercourse, sperm can survive for 3 days in the uterus and oviducts. Ovulation can occur any time from day 13 to day 15 and an egg cell can live for 2 days after ovulation.

Which is the best estimate of the length of the fertile phase of the menstrual cycle?

**A** 2 days **B** 3 days **C** 5 days **D** 7 days

**13** What are symptoms of syphilis?

**A** cough up blood, pain when breathing, fatigue

**B** pain when urinating, yellow or green discharge from the penis, swollen testicles

**C** rash, ulcers, blindness, paralysis, mental confusion

**D** tremors, clumsiness, memory loss, mood changes



https://xtremepape.rs/

**14**

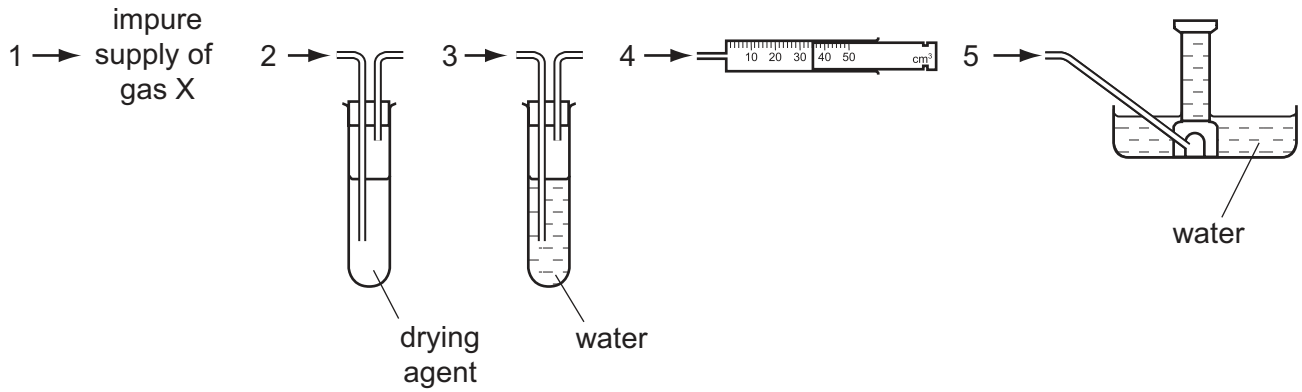

A gas X is insoluble in water and less dense than air.

An impure supply of X contains water vapour and a water-soluble impurity.

In which order should pieces of apparatus be joined together to collect a pure, dry sample of X?

**A** 1, 2, 3, 4 **B** 1, 2, 3, 5 **C** 1, 3, 2, 5 **D** 1, 3, 2, 4

**15** The symbol for an atom of potassium is $^{39}_{19}K$ .

What does the number 39 represent for an atom of potassium?

**A** its position in the Periodic Table

**B** the number of electrons plus protons plus neutrons

**C** the number of nucleons

**D** the number of protons



https://xtremepape.rs/

**16** Which diagram shows the electron arrangement in calcium fluoride?

Only the outer shell electrons are shown.

**A**

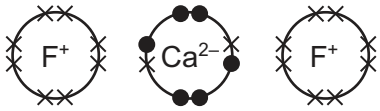


key

● = electrons from calcium

× = electrons from fluorine

**B**

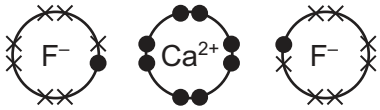


**C**

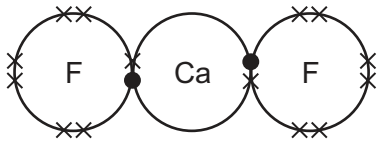


**D**

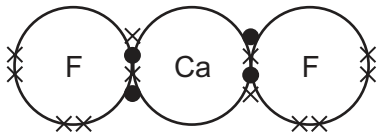


**17** A molecule of carbon disulfide, $CS_2$, contains one carbon atom covalently bonded to two sulfur atoms.

S═C═S

How many electrons make up all of the covalent bonds in one molecule of $CS_2$?

**A** 2 **B** 4 **C** 6 **D** 8

**18** In the Haber process, nitrogen reacts with hydrogen to form ammonia.

What is the balanced equation for this process?

**A** $N_2 + H_2 \rightarrow 2NH_3$

**B** $N_2 + 3H_2 \rightarrow N_2H_6$

**C** $N_2 + 3H_2 \rightarrow 2NH_3$

**D** $N_2 + 6H_2 \rightarrow 2NH_3$



https://xtremepape.rs/

**19** A man suffering from an excess of acid in his stomach has no indigestion tablets.

Which substance could he take to neutralise this acidity?

**A** aspirin (pH 6 in solution)

**B** bicarbonate of soda (pH 8 in solution)

**C** lemon juice (pH 5)

**D** salt water (pH 7)

**20** In 2011, the existence of the element with atomic number 114 was confirmed.

This element is placed directly under lead in the Periodic Table.

Which row describes this element?

| | number of outer electrons | metal or non-metal |
|---|---|---|
| **A** | 4 | non-metal |
| **B** | 4 | metal |
| **C** | 7 | non-metal |
| **D** | 7 | metal |

**21** Copper is a typical metal.

What is **not** a property of copper?

**A** ductile (can be drawn into wires)

**B** good conductor of heat

**C** high melting point

**D** poor conductor of electricity

**22** Metal X reacts with the oxide of metal Y but not with the oxide of metal Z.

What is the order of reactivity of the metals X, Y and Z?

| | most reactive → | | least reactive |
|---|---|---|---|
| **A** | X | Z | Y |
| **B** | Y | X | Z |
| **C** | Z | X | Y |
| **D** | Z | Y | X |



https://xtremepape.rs/

**23**

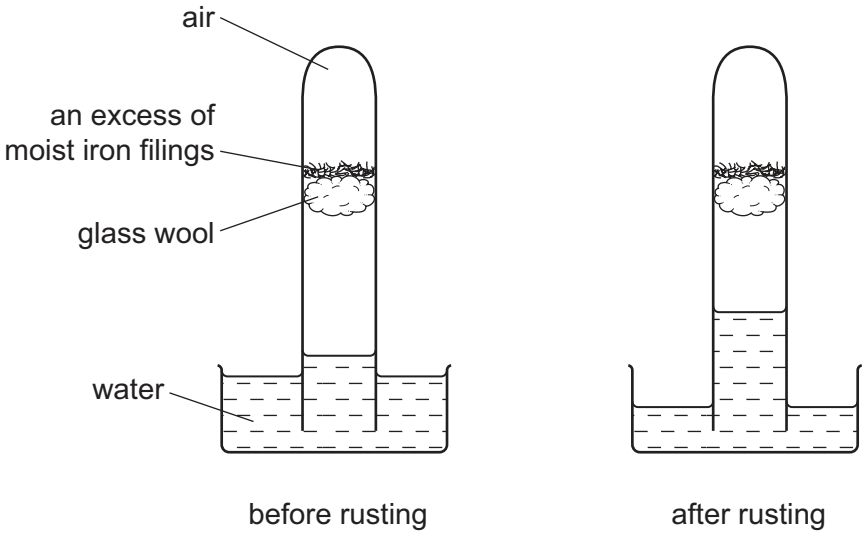

The diagram shows apparatus used to investigate the rusting of iron.

Which statement is correct?

**A** The amount of gas remaining is 79% of the original volume.

**B** The iron acts as a catalyst in this experiment.

**C** The iron only reacts with the nitrogen in the air.

**D** The volume of gas remaining is about one fifth of the original volume.

**24** Which compound will **not** produce ammonia when heated with ammonium sulfate?

**A** calcium oxide

**B** magnesium oxide

**C** sodium hydroxide

**D** sulfuric acid

**25** Which statement about a homologous series is correct?

**A** The boiling point increases with decreasing relative molecular mass.

**B** The members have the same chemical formula.

**C** The members have similar chemical properties.

**D** The relative molecular masses of consecutive members differ by 12.

© UCLES 2013


https://xtremepape.rs/

**26** Which compound undergoes an addition reaction with bromine?

**A**

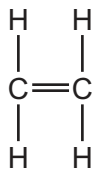

**B**

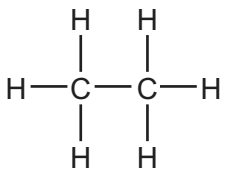

**C**

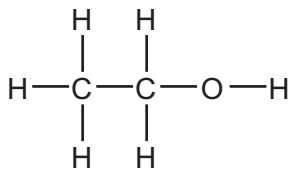

**D**

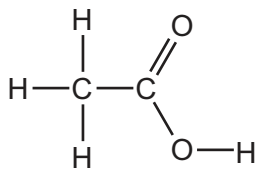

**27**

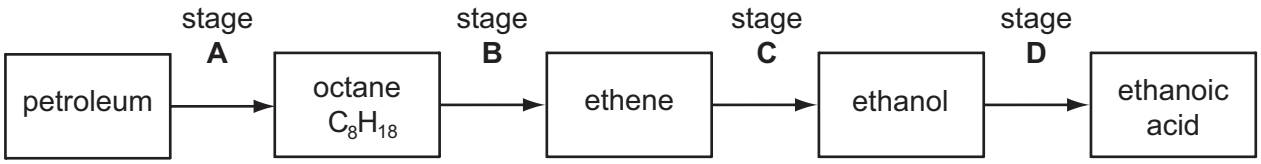

The diagram shows four stages in a reaction scheme.

Which stage involves an addition reaction?

**28**

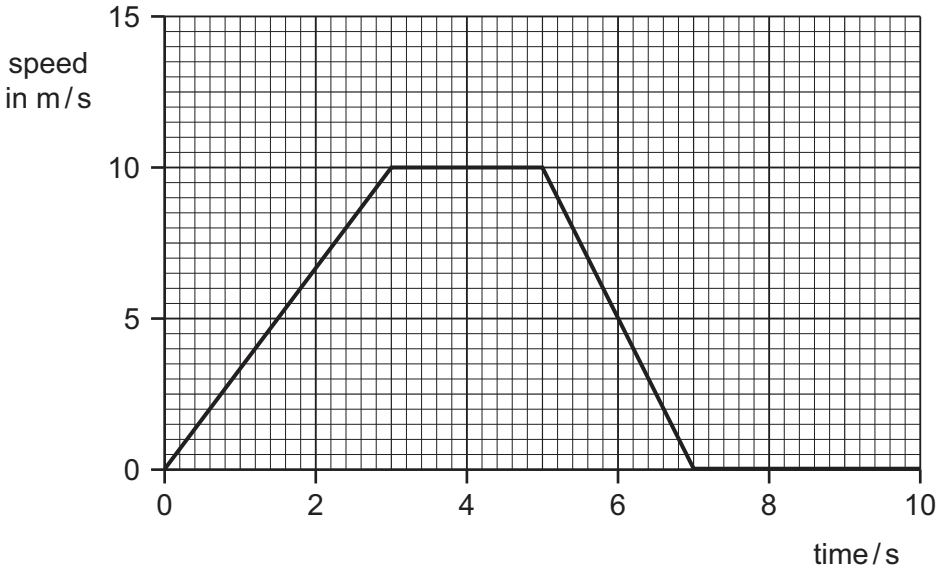

The graph shows the speed of a car over the first ten seconds of a journey.

Which statement about the acceleration of the car between 3 s and 5 s is true?

**A** The acceleration decreases.

**B** The acceleration increases.

**C** The acceleration is zero.

**D** The acceleration is 10 m / s.



https://xtremepape.rs/

**29**

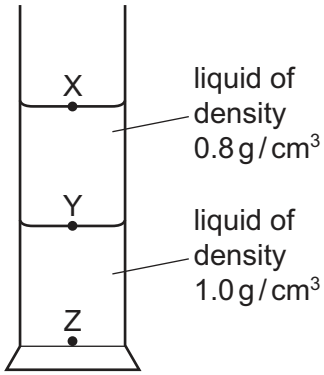

Two liquids form separate layers in a measuring cylinder. The two liquids cannot be mixed. The upper liquid has a density of $0.8\,g/cm^3$ and the lower liquid has a density of $1.0\,g/cm^3$.

A cube of material has a mass of 20 g. The length of each side of the cube is 2 cm. The cube is carefully lowered into the measuring cylinder.

What is the density of the cube material and the final position of the cube in the measuring cylinder?

| | density $g/cm^3$ | final position |
|---|---|---|
| **A** | 0.4 | X |
| **B** | 0.4 | Y |
| **C** | 2.5 | Y |
| **D** | 2.5 | Z |

**30** If a nut and bolt are difficult to undo, it may be easier to turn the nut by using a longer spanner.

This is because the longer spanner gives

**A** a larger turning moment.

**B** a smaller turning moment.

**C** less friction.

**D** more friction.



https://xtremepape.rs/

**31**

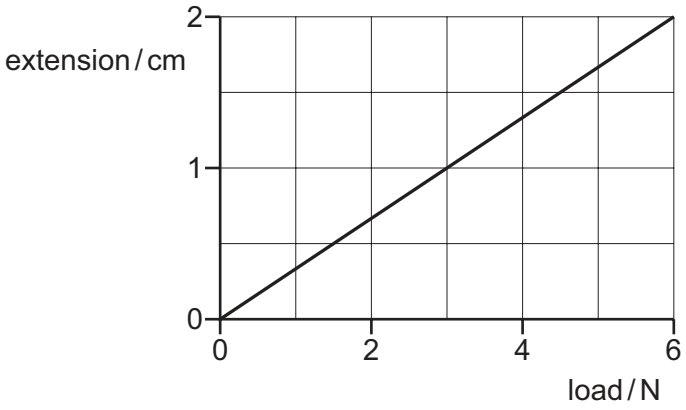

The extension-load graph is for a spring.

The original length of the spring was 10 cm.

Which load would give a spring length of 15 cm?

**A** 5 N **B** 15 N **C** 30 N **D** 45 N

**32**

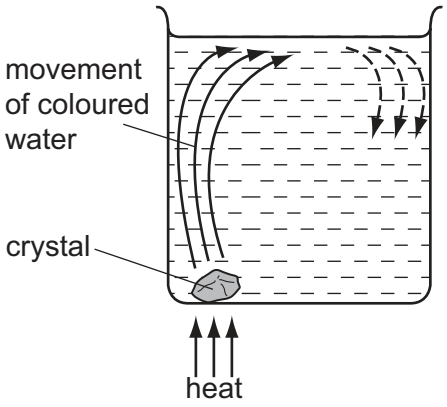

The diagram shows a coloured crystal being heated in a beaker of water.
The crystal dissolves and the coloured water circulates around the beaker.

What is happening to cause the water above the crystal to rise?

**A** The water contracts and its density decreases.

**B** The water contracts and its density increases.

**C** The water expands and its density decreases.

**D** The water expands and its density increases.



https://xtremepape.rs/

**33** A ray of light travels from air into glass. The refractive index of the glass is 1.5.

Which of the following pairs of angles are correct?

| | angle of incidence | angle of refraction |
|---|---|---|
| **A** | 21.5° | 20.0° |
| **B** | 40.0° | 30.0° |
| **C** | 60.0° | 35.3° |
| **D** | 80.0° | 53.3° |

**34**

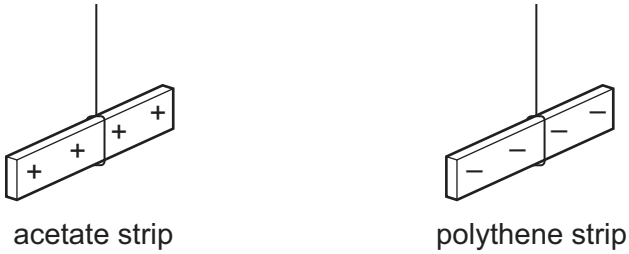

The diagram shows a positively charged acetate strip and a negatively charged polythene strip that are freely suspended.

Two rods X and Y are brought up in turn to these two strips.

Rod X attracts the acetate strip but repels the polythene strip.
Rod Y does not repel either the acetate strip or the polythene strip.

Which type of charge is on each rod?

| | rod X | rod Y |
|---|---|---|
| **A** | negative | positive |
| **B** | negative | uncharged |
| **C** | positive | negative |
| **D** | positive | uncharged |



https://xtremepape.rs/

**35**

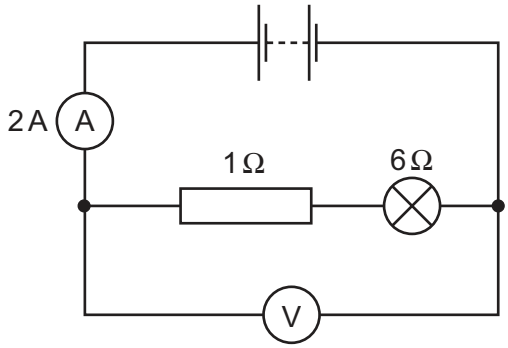

A series circuit consists of a battery, an ammeter, a lamp and a resistor. A voltmeter is placed across the lamp and the resistor.

What is the voltmeter reading?

**A** 2 V **B** 10 V **C** 12 V **D** 14 V

**36** A small heater operates at 12 V, 2 A.

How much energy is used in 5 minutes?

**A** 30 J **B** 120 J **C** 1800 J **D** 7200 J

**37** What is an example of induced magnetism?

**A** a compass needle pointing north

**B** a north pole attracting iron filings

**C** a north pole repelling a north pole

**D** a negatively charged balloon attracting small pieces of paper



https://xtremepape.rs/

**38**

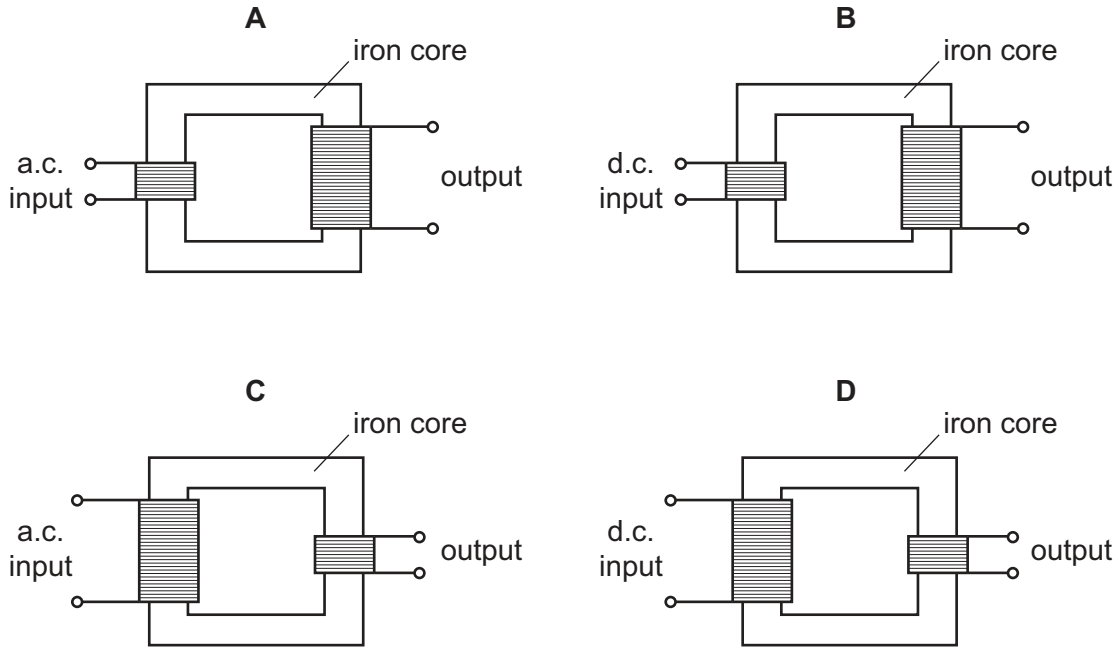

Which transformer arrangement produces an output voltage that is larger than the input voltage?

**39** A nucleus of the element cobalt may be represented by the symbol $^{59}_{27}Co$.

What is the structure of this nucleus?

| | number of protons | number of neutrons |
|---|---|---|
| **A** | 27 | 32 |
| **B** | 27 | 59 |
| **C** | 59 | 27 |
| **D** | 59 | 32 |



https://xtremepape.rs/

**40** In an experiment to find the half-life of a radioactive nuclide, the following results were obtained.

| activity / counts per min | 4100 | 2800 | 1900 | 1300 | 900 | 600 |
|---|---|---|---|---|---|---|
| time / min | 0 | 2 | 4 | 6 | 8 | 10 |

What is the **approximate** half-life of the nuclide?

**A** 2 min **B** 4 min **C** 6 min **D** 8 min



https://xtremepape.rs/

**BLANK PAGE**



https://xtremepape.rs/

**BLANK PAGE**



https://xtremepape.rs/

## DATA SHEET
## The Periodic Table of the Elements

| Group I | Group II | | | | | | | | | | | Group III | Group IV | Group V | Group VI | Group VII | Group 0 |
|---|---|---|---|---|---|---|---|---|---|---|---|---|---|---|---|---|---|
| | | | | | | | 1 **H** Hydrogen 1 | | | | | | | | | | 4 **He** Helium 2 |
| 7 **Li** Lithium 3 | 9 **Be** Beryllium 4 | | | | | | | | | | | 11 **B** Boron 5 | 12 **C** Carbon 6 | 14 **N** Nitrogen 7 | 16 **O** Oxygen 8 | 19 **F** Fluorine 9 | 20 **Ne** Neon 10 |
| 23 **Na** Sodium 11 | 24 **Mg** Magnesium 12 | | | | | | | | | | | 27 **Al** Aluminium 13 | 28 **Si** Silicon 14 | 31 **P** Phosphorus 15 | 32 **S** Sulfur 16 | 35.5 **Cl** Chlorine 17 | 40 **Ar** Argon 18 |
| 39 **K** Potassium 19 | 40 **Ca** Calcium 20 | 45 **Sc** Scandium 21 | 48 **Ti** Titanium 22 | 51 **V** Vanadium 23 | 52 **Cr** Chromium 24 | 55 **Mn** Manganese 25 | 56 **Fe** Iron 26 | 59 **Co** Cobalt 27 | 59 **Ni** Nickel 28 | 64 **Cu** Copper 29 | 65 **Zn** Zinc 30 | 70 **Ga** Gallium 31 | 73 **Ge** Germanium 32 | 75 **As** Arsenic 33 | 79 **Se** Selenium 34 | 80 **Br** Bromine 35 | 84 **Kr** Krypton 36 |
| 85 **Rb** Rubidium 37 | 88 **Sr** Strontium 38 | 89 **Y** Yttrium 39 | 91 **Zr** Zirconium 40 | 93 **Nb** Niobium 41 | 96 **Mo** Molybdenum 42 | **Tc** Technetium 43 | 101 **Ru** Ruthenium 44 | 103 **Rh** Rhodium 45 | 106 **Pd** Palladium 46 | 108 **Ag** Silver 47 | 112 **Cd** Cadmium 48 | 115 **In** Indium 49 | 119 **Sn** Tin 50 | 122 **Sb** Antimony 51 | 128 **Te** Tellurium 52 | 127 **I** Iodine 53 | 131 **Xe** Xenon 54 |
| 133 **Cs** Caesium 55 | 137 **Ba** Barium 56 | 139 **La** Lanthanum 57 * | 178 **Hf** Hafnium 72 | 181 **Ta** Tantalum 73 | 184 **W** Tungsten 74 | 186 **Re** Rhenium 75 | 190 **Os** Osmium 76 | 192 **Ir** Iridium 77 | 195 **Pt** Platinum 78 | 197 **Au** Gold 79 | 201 **Hg** Mercury 80 | 204 **Tl** Thallium 81 | 207 **Pb** Lead 82 | 209 **Bi** Bismuth 83 | **Po** Polonium 84 | **At** Astatine 85 | **Rn** Radon 86 |
| **Fr** Francium 87 | 226 **Ra** Radium 88 | 227 **Ac** Actinium 89 † | | | | | | | | | | | | | | | |

| | | | | | | | | | | | | | |
|---|---|---|---|---|---|---|---|---|---|---|---|---|---|
| 140 **Ce** Cerium 58 | 141 **Pr** Praseodymium 59 | 144 **Nd** Neodymium 60 | **Pm** Promethium 61 | 150 **Sm** Samarium 62 | 152 **Eu** Europium 63 | 157 **Gd** Gadolinium 64 | 159 **Tb** Terbium 65 | 162 **Dy** Dysprosium 66 | 165 **Ho** Holmium 67 | 167 **Er** Erbium 68 | 169 **Tm** Thulium 69 | 173 **Yb** Ytterbium 70 | 175 **Lu** Lutetium 71 |
| 232 **Th** Thorium 90 | **Pa** Protactinium 91 | 238 **U** Uranium 92 | **Np** Neptunium 93 | **Pu** Plutonium 94 | **Am** Americium 95 | **Cm** Curium 96 | **Bk** Berkelium 97 | **Cf** Californium 98 | **Es** Einsteinium 99 | **Fm** Fermium 100 | **Md** Mendelevium 101 | **No** Nobelium 102 | **Lr** Lawrencium 103 |

*58-71 Lanthanoid series
†90-103 Actinoid series

Key

| a | |
|---|---|
| **X** | a = relative atomic mass |
| | **X** = atomic symbol |
| b | b = proton (atomic) number |

The volume of one mole of any gas is 24 $dm^3$ at room temperature and pressure (r.t.p.).

Permission to reproduce items where third-party owned material protected by copyright is included has been sought and cleared where possible. Every reasonable effort has been made by the publisher (UCLES) to trace copyright holders, but if any items requiring clearance have unwittingly been included, the publisher will be pleased to make amends at the earliest possible opportunity.

Cambridge International Examinations is part of the Cambridge Assessment Group. Cambridge Assessment is the brand name of University of Cambridge Local Examinations Syndicate (UCLES), which is itself a department of the University of Cambridge.

© UCLES 2013



https://xtremepape.rs/